2D Shapes and their Properties

Can you guess the shapes?

I am a flat or 2D shape.

I have one curved edge.

I have no corners.

Which shape am I?

I am a Circle.

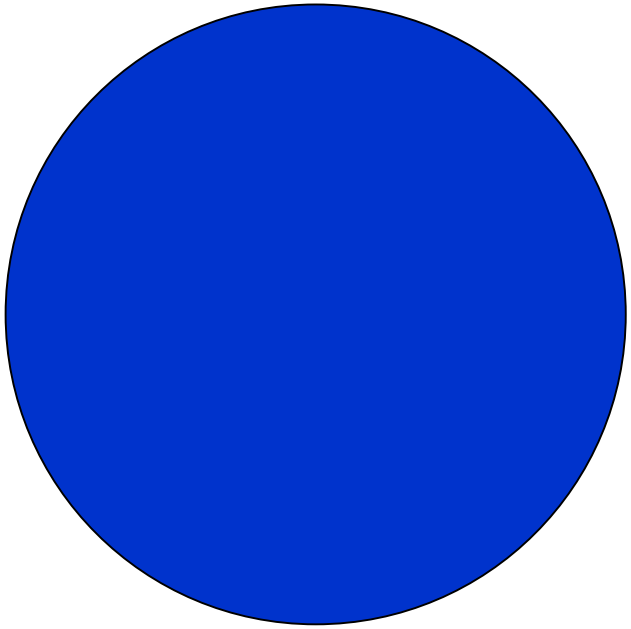

I am a flat or 2D shape.

I have 4 straight edges.

My edges are the same length.

I have 4 corners.

Which shape am I?

I am a Square.

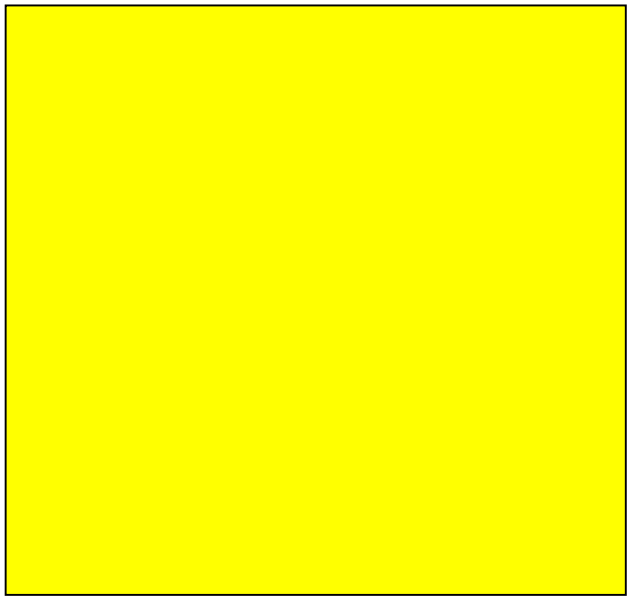

I am a flat or 2D shape.

I have 3 straight edges.

I have 3 corners.

Which shape am I?

I am a Triangle.

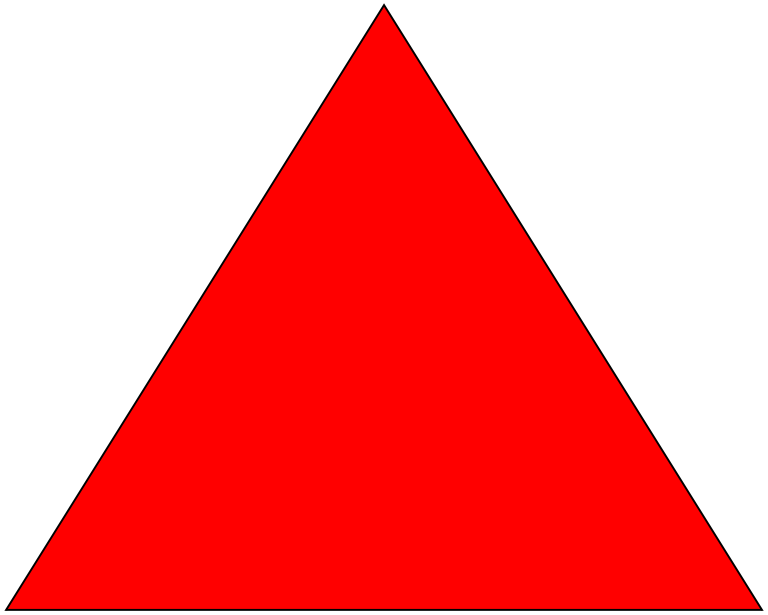

I am a flat or 2D shape.

I have 4 straight edges.

2 edges are shorter and 2 are longer.

I have 4 corners.

Which shape am I?

I am a Rectangle.

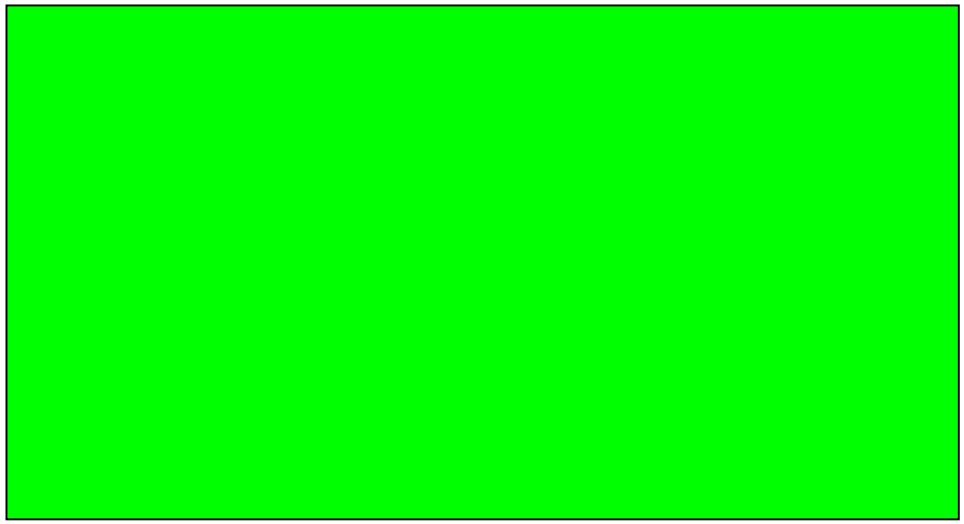

How many did you get right?

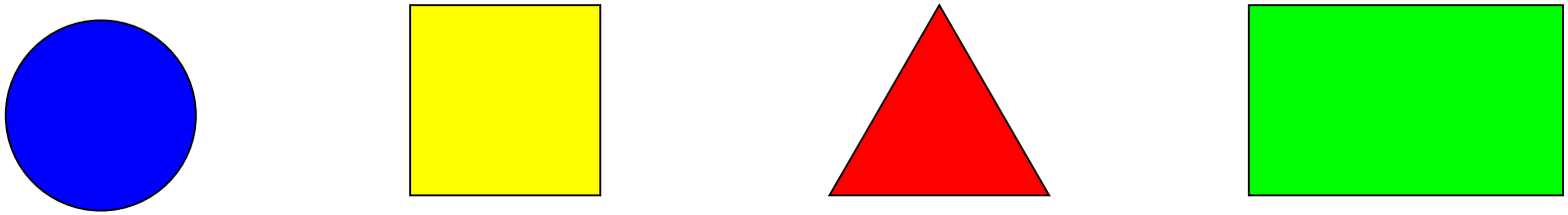